## Quiz Summary

AVERAGE SCORE

37% • 4.8/13 PTS

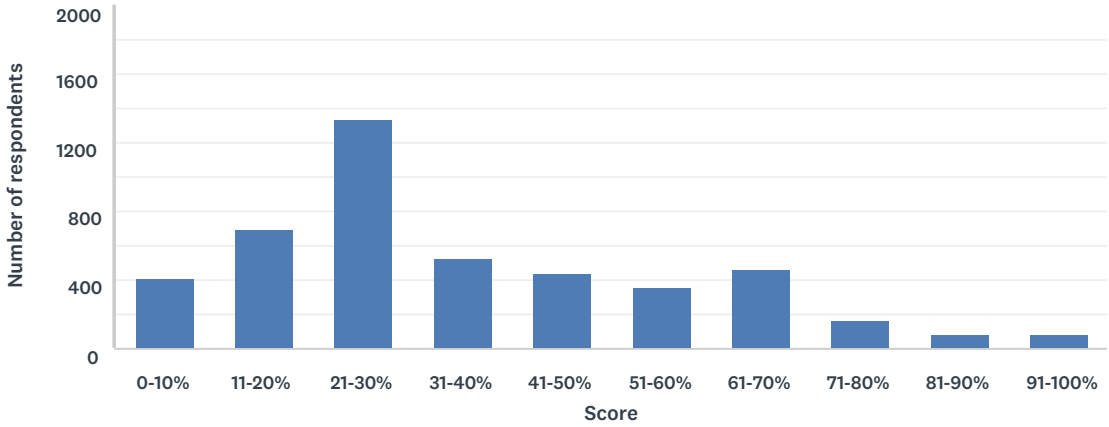


| STATISTICS | | |
|---|---|---|
| Lowest Score | Median | Highest Score |
| 0% | 31% | 100% |

Mean: 37%

Standard Deviation: 21%

### Question Ranking

| QUESTIONS (13) | DIFFICULTY | AVERAGE SCORE |
|---|---|---|
| **Q8** In low income countries across the world, how many girls finish primary school? | 1 | 16% |
| **Q12** Tigers, Giant Pandas and Black Rhinos were listed as threatened species in 1996. Since then, have any of these species become more critically endangered? | 2 | 17% |
| **Q9** There are two billion children in the world today, aged 0 to 15 years old. How many children will there be in the year 2100 according to the United Nations? | 3 | 20% |
| **Q7** The United Nations predicts that by 2100 the world population will have increased by another 4 billion people. What is the main reason? | 4 | 23% |
| **Q5** Worldwide, 30-year-old men have spent 10 years in school, on average. How many years have women of the same age spent in school? | 5 | 23% |
| **Q11** What is the life expectancy of the world population? | 6 | 33% |
| **Q2** How many of the world's 1-year-old children today have been vaccinated against some disease? | 7 | 36% |
| **Q4** Where does the majority of the world population live? | 8 | 38% |
| **Q10** How many people in the world have some access to electricity? | 9 | 39% |
| **Q3** How did the number of deaths per year from natural disasters change over the last hundred years? | 10 | 41% |
| **Q6** There are roughly seven billion people in the world today. Which map shows where people live? (Each figure represents 1 billion people.) | 11 | 42% |
| **Q1** In the last 20 years the proportion of people living in extreme poverty worldwide has...? | 12 | 52% |
| **Q13** The global climate experts believe that, over the next 100 years, the average temperature will: | 13 | 95% |

# Q1

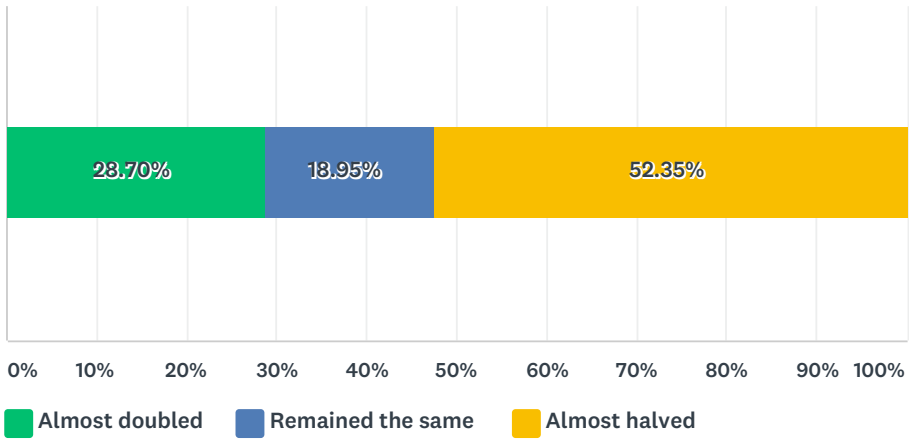

In the last 20 years the proportion of people living in extreme poverty worldwide has...?

Answered: 4,571 Skipped: 0

| QUIZ STATISTICS | | | |
|---|---|---|---|
| Percent Correct<br>52% | Average Score<br>0.5/1.0 (52%) | Standard Deviation<br>0.50 | Difficulty<br>12/13 |

| ANSWER CHOICES | SCORE | RESPONSES | |
|---|---|---|---|
| Almost doubled | 0/1 | 28.70% | 1,312 |
| Remained the same | 0/1 | 18.95% | 866 |
| ✓ Almost halved | 1/1 | 52.35% | 2,393 |
| **TOTAL** | | | **4,571** |

# Q2

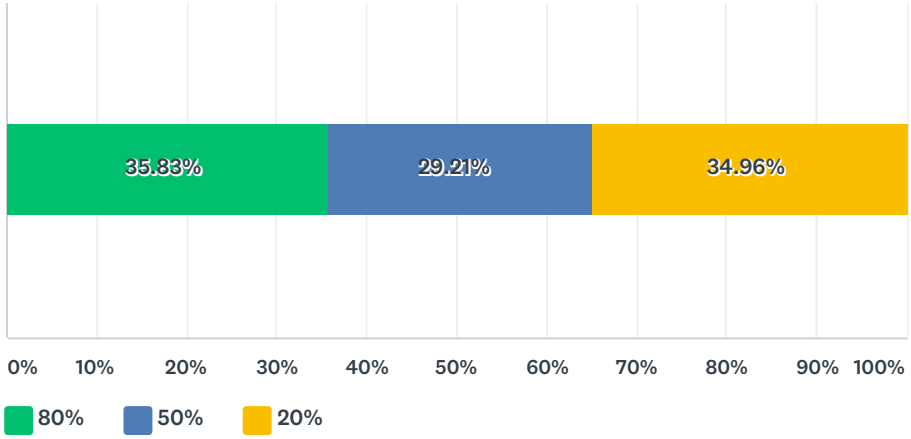

How many of the world's 1-year-old children today have been vaccinated against some disease?

Answered: 4,571 Skipped: 0

| QUIZ STATISTICS | | | |
|---|---|---|---|
| Percent Correct<br>36% | Average Score<br>0.4/1.0 (36%) | Standard Deviation<br>0.48 | Difficulty<br>7/13 |

| ANSWER CHOICES | SCORE | RESPONSES | |
|---|---|---|---|
| ✓ 80% | 1/1 | 35.83% | 1,638 |
| 50% | 0/1 | 29.21% | 1,335 |
| 20% | 0/1 | 34.96% | 1,598 |
| **TOTAL** | | | **4,571** |

# Q3

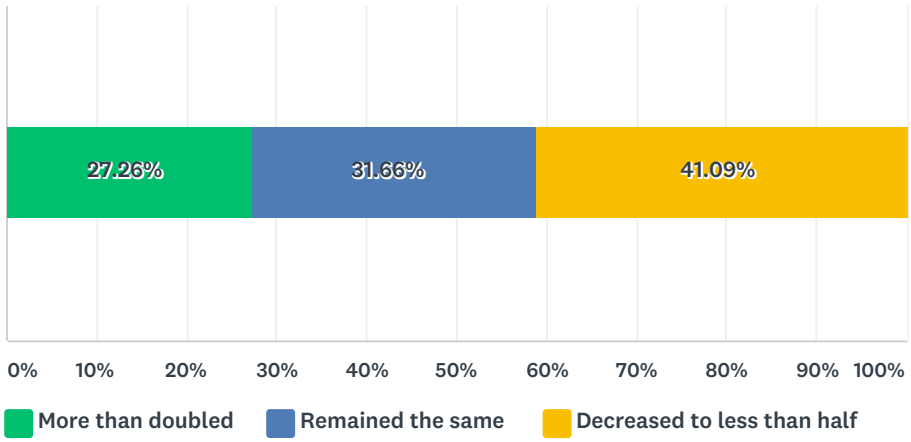

How did the number of deaths per year from natural disasters change over the last hundred years?

Answered: 4,571 Skipped: 0

| QUIZ STATISTICS | | | |
|---|---|---|---|
| Percent Correct<br>41% | Average Score<br>0.4/1.0 (41%) | Standard Deviation<br>0.49 | Difficulty<br>10/13 |

| ANSWER CHOICES | SCORE | RESPONSES | |
|---|---|---|---|
| More than doubled | 0/1 | 27.26% | 1,246 |
| Remained the same | 0/1 | 31.66% | 1,447 |
| ✓ Decreased to less than half | 1/1 | 41.09% | 1,878 |
| **TOTAL** | | | **4,571** |

# Q4

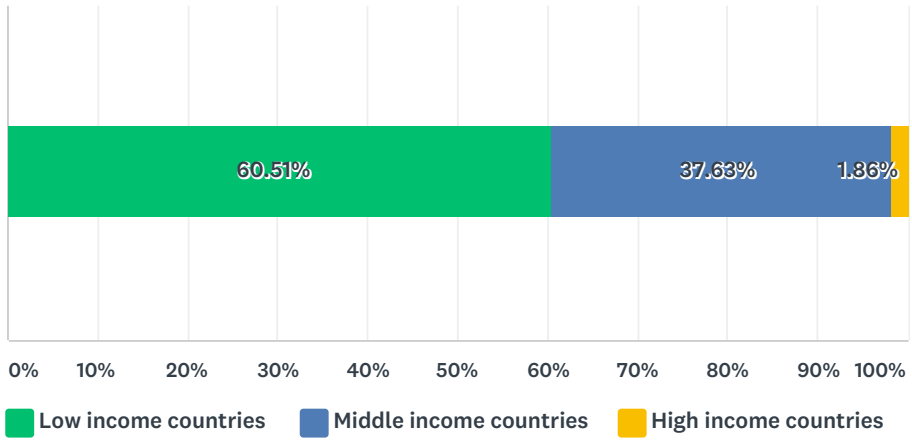

Where does the majority of the world population live?

Answered: 4,571 Skipped: 0

| QUIZ STATISTICS | | | |
|---|---|---|---|
| Percent Correct<br>38% | Average Score<br>0.4/1.0 (38%) | Standard Deviation<br>0.48 | Difficulty<br>8/13 |

| ANSWER CHOICES | SCORE | RESPONSES | |
|---|---|---|---|
| Low income countries | 0/1 | 60.51% | 2,766 |
| ✓ Middle income countries | 1/1 | 37.63% | 1,720 |
| High income countries | 0/1 | 1.86% | 85 |
| **TOTAL** | | | **4,571** |

# Q5

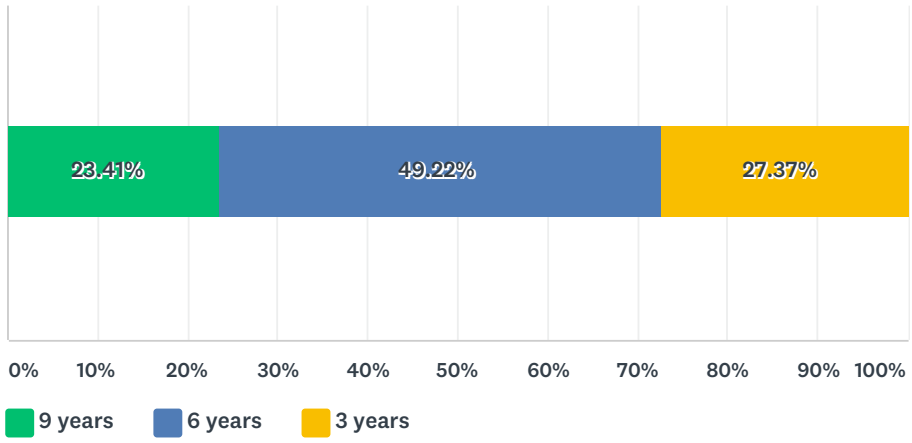

Worldwide, 30-year-old men have spent 10 years in school, on average. How many years have women of the same age spent in school?

Answered: 4,571 Skipped: 0

| QUIZ STATISTICS | | | |
|---|---|---|---|
| Percent Correct<br>23% | Average Score<br>0.2/1.0 (23%) | Standard Deviation<br>0.42 | Difficulty<br>5/13 |

| ANSWER CHOICES | SCORE | RESPONSES | |
|---|---|---|---|
| ✓ 9 years | 1/1 | 23.41% | 1,070 |
| 6 years | 0/1 | 49.22% | 2,250 |
| 3 years | 0/1 | 27.37% | 1,251 |
| **TOTAL** | | | **4,571** |

# Q6

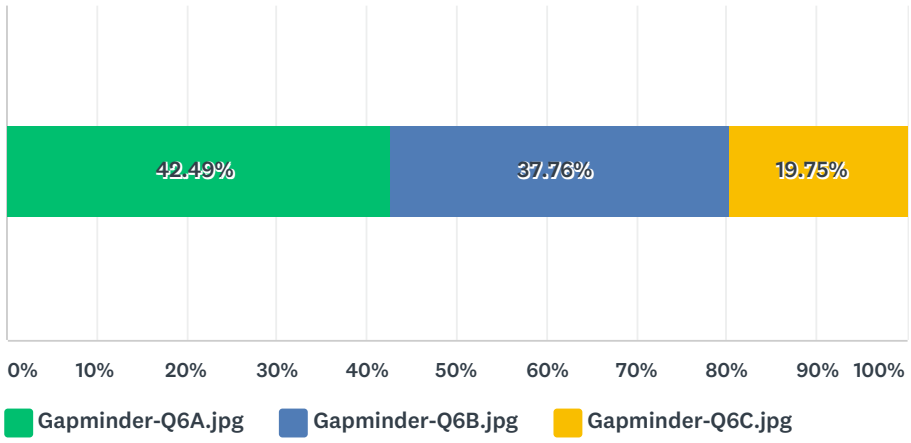

There are roughly seven billion people in the world today. Which map shows where people live? (Each figure represents 1 billion people.)

Answered: 4,571 Skipped: 0

| QUIZ STATISTICS | | | |
|---|---|---|---|
| Percent Correct<br>42% | Average Score<br>0.4/1.0 (42%) | Standard Deviation<br>0.49 | Difficulty<br>11/13 |

| ANSWER CHOICES | SCORE | RESPONSES | |
|---|---|---|---|
| ✓ 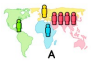 | 1/1 | 42.49% | 1,942 |
| 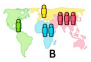 | 0/1 | 37.76% | 1,726 |
| 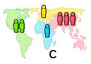 | 0/1 | 19.75% | 903 |
| **TOTAL** | | | **4,571** |

# Q7

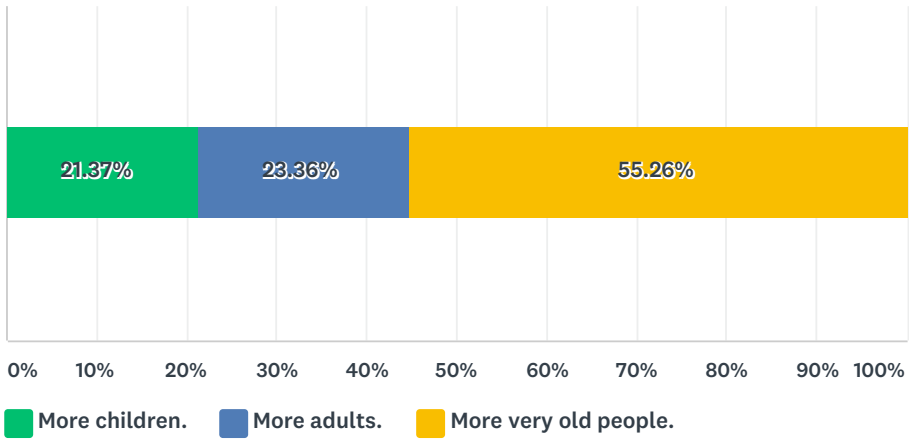

The United Nations predicts that by 2100 the world population will have increased by another 4 billion people. What is the main reason?

Answered: 4,571 Skipped: 0

| QUIZ STATISTICS | | | |
|---|---|---|---|
| Percent Correct<br>23% | Average Score<br>0.2/1.0 (23%) | Standard Deviation<br>0.42 | Difficulty<br>4/13 |

| ANSWER CHOICES | SCORE | RESPONSES | |
|---|---|---|---|
| More children. | 0/1 | 21.37% | 977 |
| ✓ More adults. | 1/1 | 23.36% | 1,068 |
| More very old people. | 0/1 | 55.26% | 2,526 |
| **TOTAL** | | | **4,571** |

# Q8

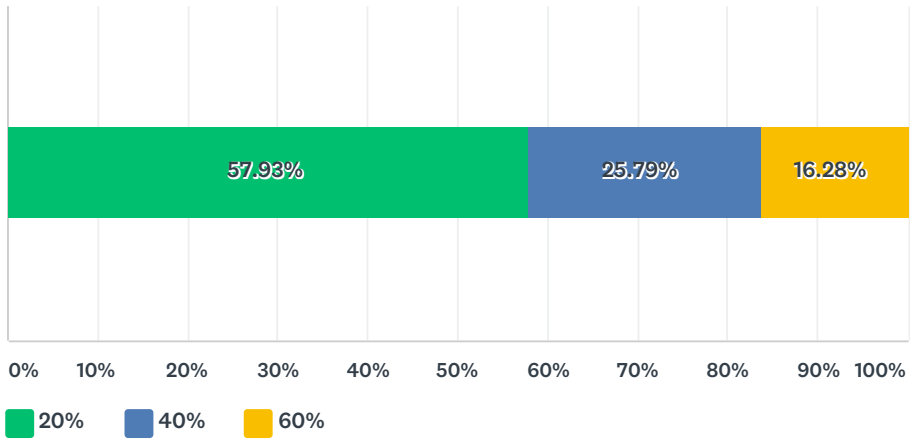

In low income countries across the world, how many girls finish primary school?

Answered: 4,571 Skipped: 0

| QUIZ STATISTICS | | | |
|---|---|---|---|
| Percent Correct<br>16% | Average Score<br>0.2/1.0 (16%) | Standard Deviation<br>0.37 | Difficulty<br>1/13 |

| ANSWER CHOICES | SCORE | RESPONSES | |
|---|---|---|---|
| 20% | 0/1 | 57.93% | 2,648 |
| 40% | 0/1 | 25.79% | 1,179 |
| ✓ 60% | 1/1 | 16.28% | 744 |
| **TOTAL** | | | **4,571** |

# Q9

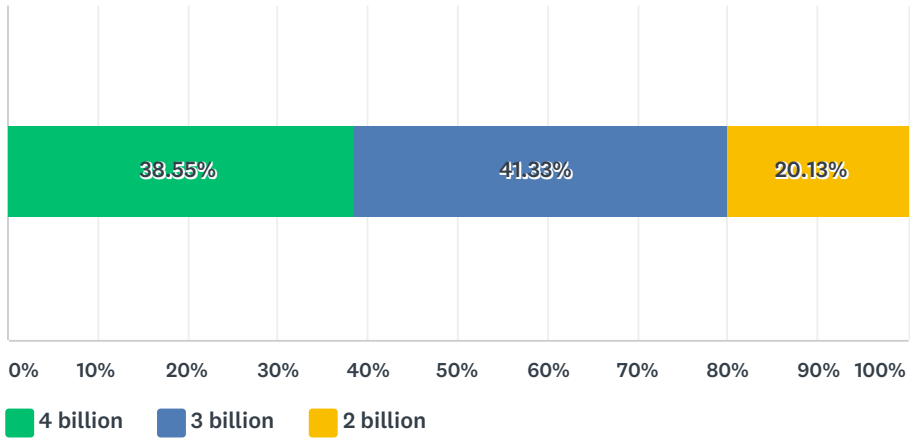

There are two billion children in the world today, aged 0 to 15 years old. How many children will there be in the year 2100 according to the United Nations?

Answered: 4,571 Skipped: 0

| QUIZ STATISTICS | | | |
|---|---|---|---|
| Percent Correct<br>20% | Average Score<br>0.2/1.0 (20%) | Standard Deviation<br>0.40 | Difficulty<br>3/13 |

| ANSWER CHOICES | SCORE | RESPONSES | |
|---|---|---|---|
| 4 billion | 0/1 | 38.55% | 1,762 |
| 3 billion | 0/1 | 41.33% | 1,889 |
| ✓ 2 billion | 1/1 | 20.13% | 920 |
| **TOTAL** | | | **4,571** |

# Q10

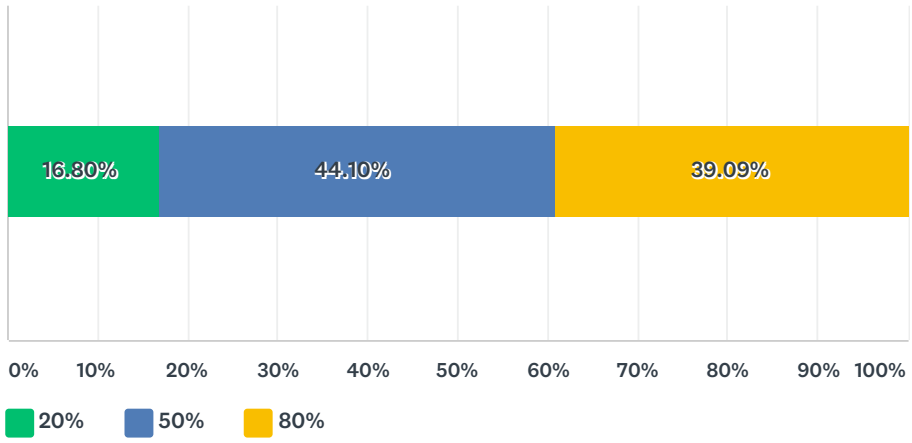

How many people in the world have some access to electricity?

Answered: 4,571 Skipped: 0

| QUIZ STATISTICS | | | |
|---|---|---|---|
| Percent Correct<br>39% | Average Score<br>0.4/1.0 (39%) | Standard Deviation<br>0.49 | Difficulty<br>9/13 |

| ANSWER CHOICES | SCORE | RESPONSES | |
|---|---|---|---|
| 20% | 0/1 | 16.80% | 768 |
| 50% | 0/1 | 44.10% | 2,016 |
| ✓ 80% | 1/1 | 39.09% | 1,787 |
| **TOTAL** | | | **4,571** |

# Q11

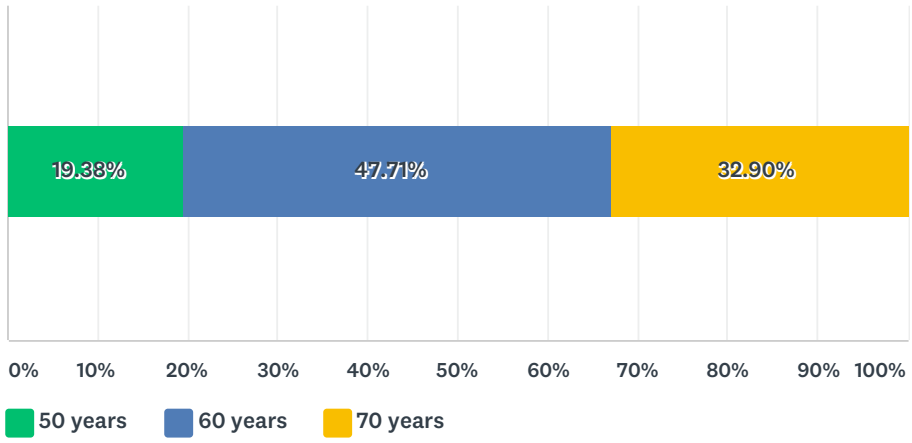

What is the life expectancy of the world population?

Answered: 4,571 Skipped: 0

| QUIZ STATISTICS | | | |
|---|---|---|---|
| Percent Correct<br>33% | Average Score<br>0.3/1.0 (33%) | Standard Deviation<br>0.47 | Difficulty<br>6/13 |

| ANSWER CHOICES | SCORE | RESPONSES | |
|---|---|---|---|
| 50 years | 0/1 | 19.38% | 886 |
| 60 years | 0/1 | 47.71% | 2,181 |
| ✓ 70 years | 1/1 | 32.90% | 1,504 |
| **TOTAL** | | | **4,571** |

# Q12

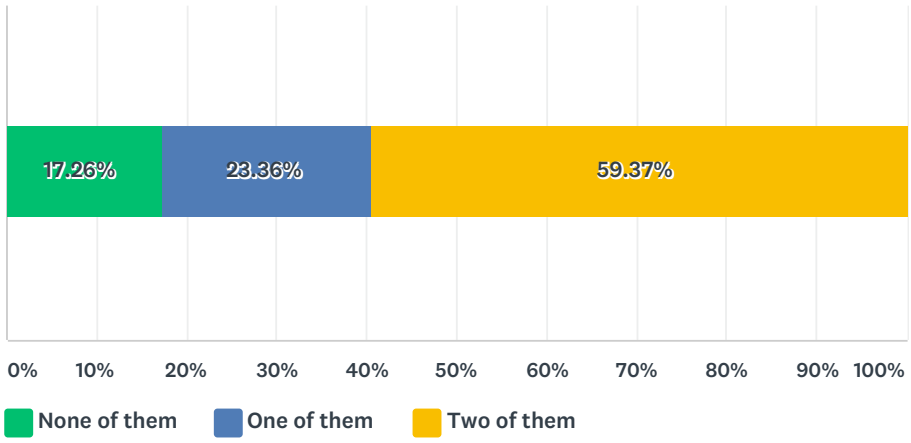

Tigers, Giant Pandas and Black Rhinos were listed as threatened species in 1996. Since then, have any of these species become more critically endangered?

Answered: 4,571 Skipped: 0

| QUIZ STATISTICS | | | |
|---|---|---|---|
| Percent Correct<br>17% | Average Score<br>0.2/1.0 (17%) | Standard Deviation<br>0.38 | Difficulty<br>2/13 |

| ANSWER CHOICES | SCORE | RESPONSES | |
|---|---|---|---|
| ✓ None of them | 1/1 | 17.26% | 789 |
| One of them | 0/1 | 23.36% | 1,068 |
| Two of them | 0/1 | 59.37% | 2,714 |
| **TOTAL** | | | **4,571** |

# Q13

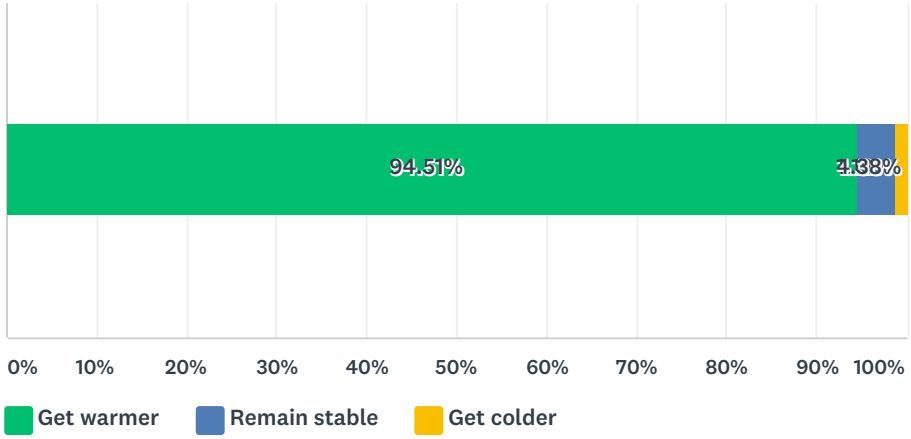

The global climate experts believe that, over the next 100 years, the average temperature will:

Answered: 4,571 Skipped: 0

| QUIZ STATISTICS | | | |
|---|---|---|---|
| Percent Correct<br>95% | Average Score<br>0.9/1.0 (95%) | Standard Deviation<br>0.23 | Difficulty<br>13/13 |

| ANSWER CHOICES | SCORE | RESPONSES | |
|---|---|---|---|
| ✓ Get warmer | 1/1 | 94.51% | 4,320 |
| Remain stable | 0/1 | 4.38% | 200 |
| Get colder | 0/1 | 1.12% | 51 |
| **TOTAL** | | | **4,571** |